Representations of ¾

For each representation below, think:

a) Could this be interpreted to represent ¾?

b) If yes, explain how it could be explained as representing ¾.

If no, explain why it could not be interpreted to represent ¾.

a) 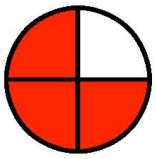

b) 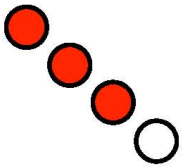

c) 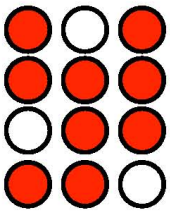

d) How many 4's are there in 3?

e) 18 crayons out of a box of 24

f) .75

g) I want to share 3 bottles of soda equally among 4 people. How much will each person get?

h) 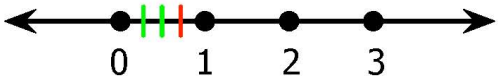

i) 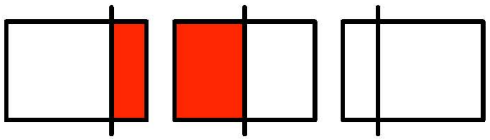

This work is licensed under a Creative Commons Attribution-Noncommercial-4.0 International License: https://creativecommons.org/licenses/by-nc/4.0/ © 2018 Mathematics Teaching and Learning to Teach School of Education • University of Michigan • Ann Arbor, MI 48109-1259 • mtlt@umich.edu